# Make patterns with 2D shapes

**1** Draw the next two shapes in each pattern.

**a)**

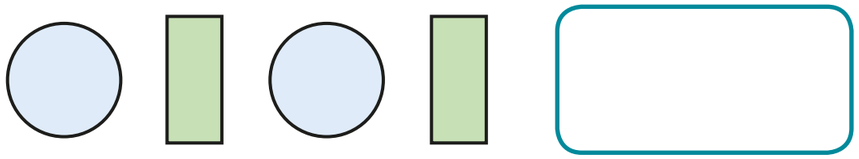

**b)**

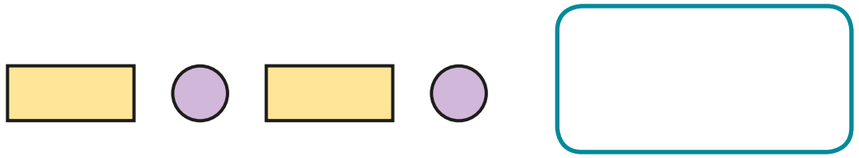

**c)**

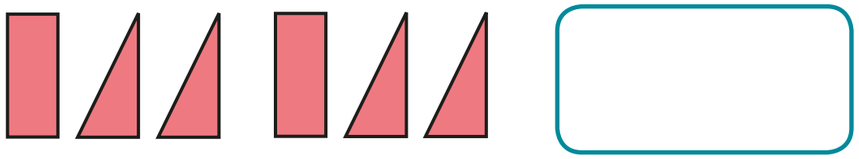

**2** Tick the shapes that fit in each pattern.

**a)**

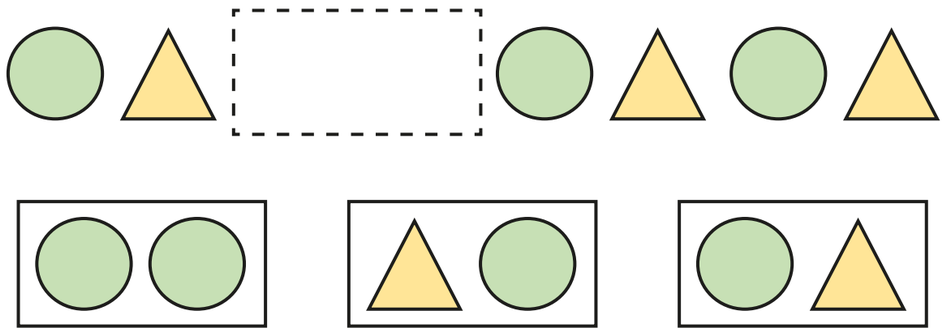

**b)**

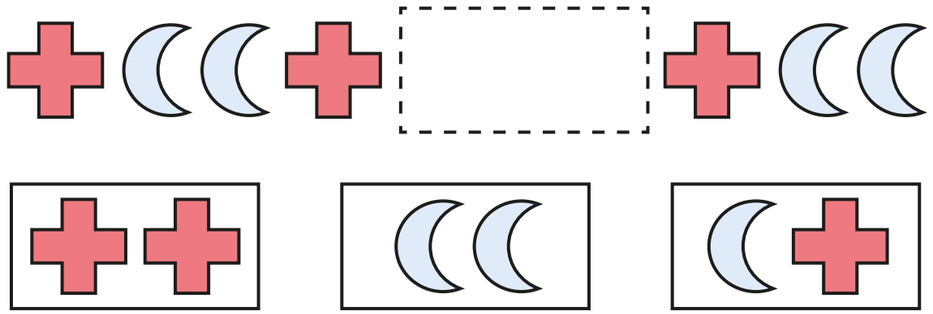

**3**

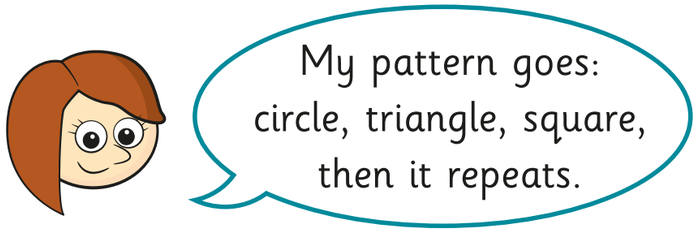


**a)** Draw the first 9 shapes in Rosie's pattern.

**b)** What is the name of the 10th shape in the pattern?

_____

**c)** What is the name of the shape to the right of the 5th shape?

_____

© White Rose Maths 2019

**4** Mo makes a pattern using 4 rectangles, 4 triangles and 4 circles.

What could Mo's pattern be?

Draw two different possibilities.

**5** Draw the 10th shape for each pattern.

**a)**

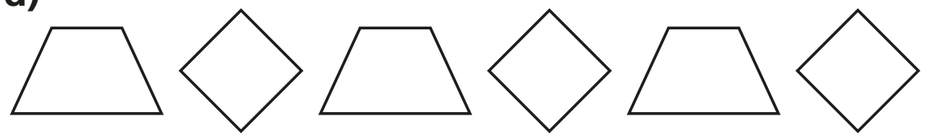

**b)**

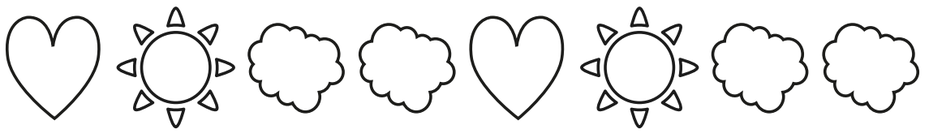

**6** Write your own repeating pattern of shapes.

For example: circle, rectangle, rectangle, circle, rectangle, rectangle ...

_____, _____, _____, _____,

_____, _____, _____, _____.

Swap with a partner and draw each other's patterns.

**7**

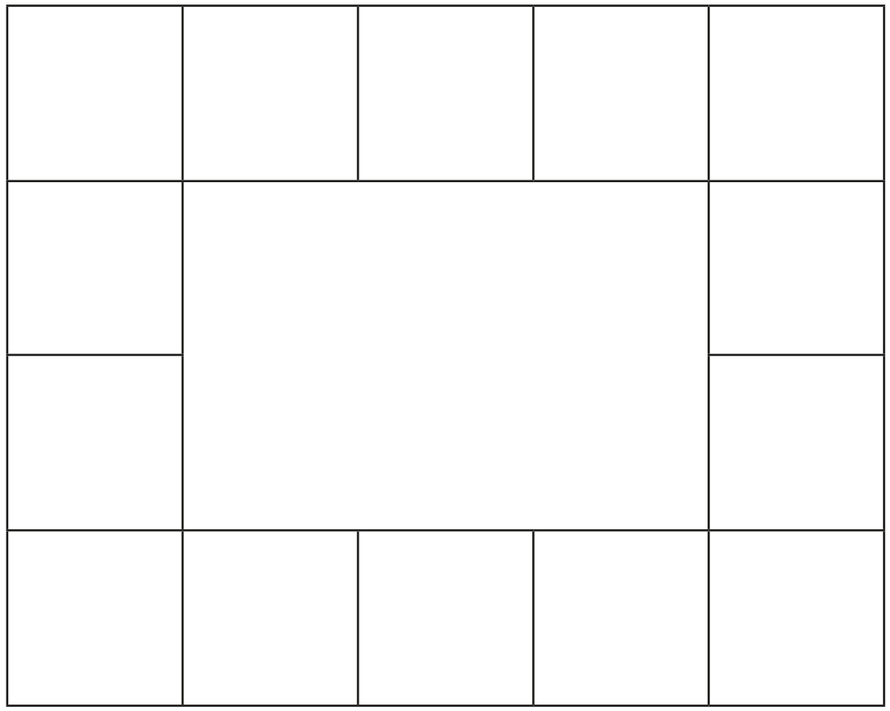

Draw a shape in each box to make a repeating pattern.

You may want to practise on a whiteboard.

© White Rose Maths 2019

# Make patterns with 3D shapes

**1** Draw the next shape in each pattern.

a) 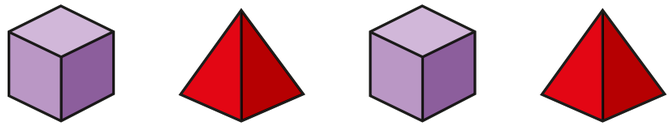

b) 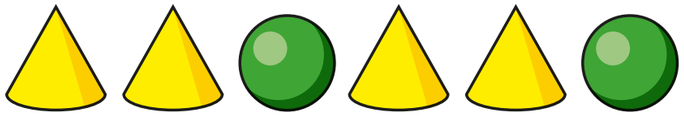

c) 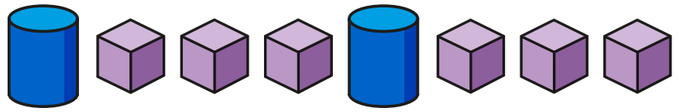

d) 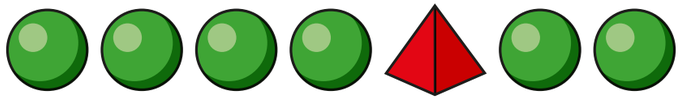

e) 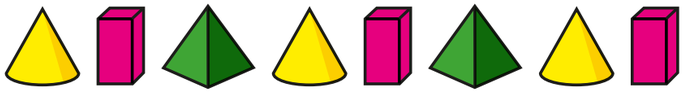

**2**

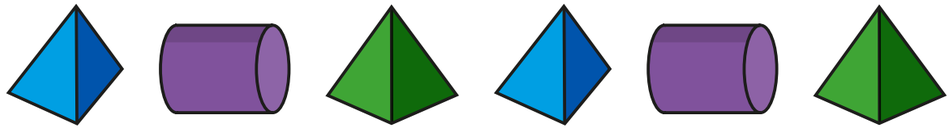

What is the name of the 3rd shape in the pattern?

_____

**3**

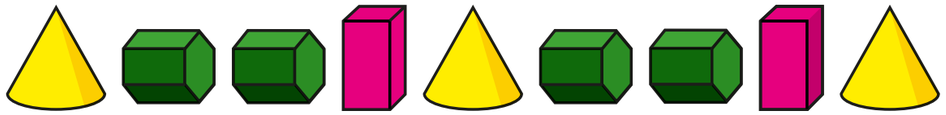

Here is a pattern made with 3D shapes.

**a)** Write the name of the 4th shape in the pattern.

_____

**b)** What would the 13th shape in the pattern be?

_____

© White Rose Maths 2019

**4** Tick the row that shows the pattern.

**a)** cube, sphere, cone, cube, sphere, cone

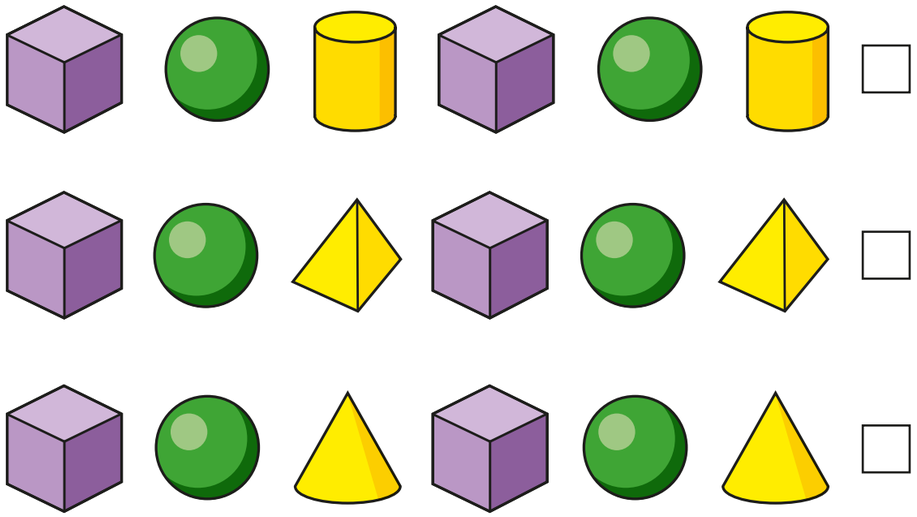

**b)** cylinder, pyramid, pyramid, cylinder, pyramid, pyramid

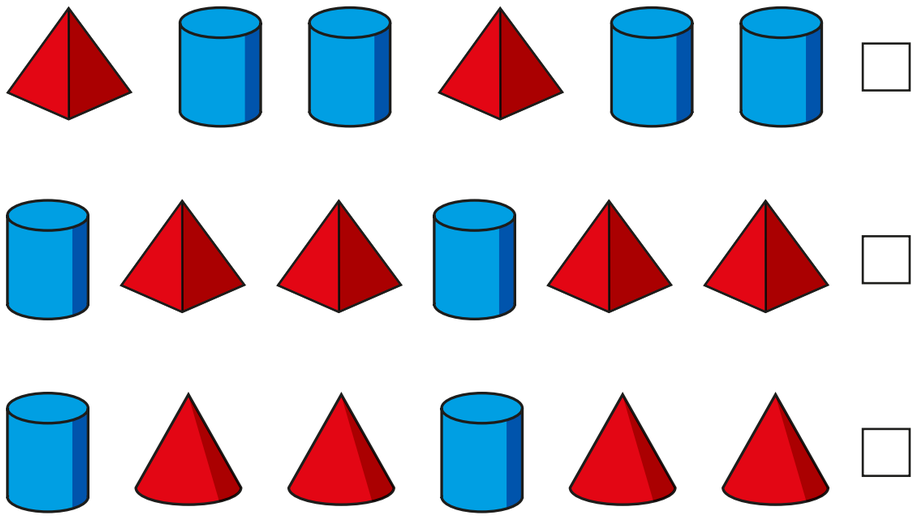

**5**

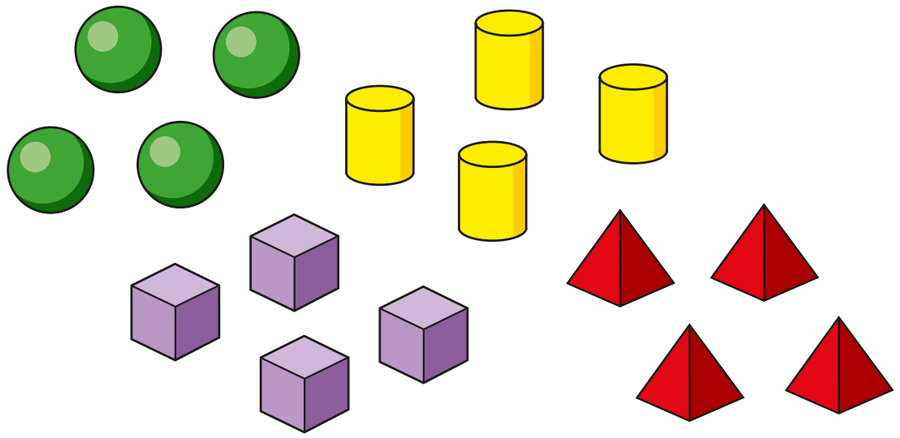

Eva is making a pattern using these shapes.

**a)** What pattern could Eva make?

**b)** Can you arrange Eva's shapes to make a symmetrical pattern?

**c)** Compare answers with a partner.

© White Rose Maths 2019