Name _____

Fractions

Copy these fractions

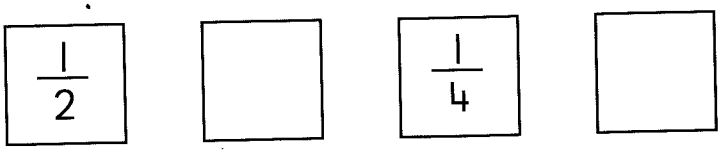

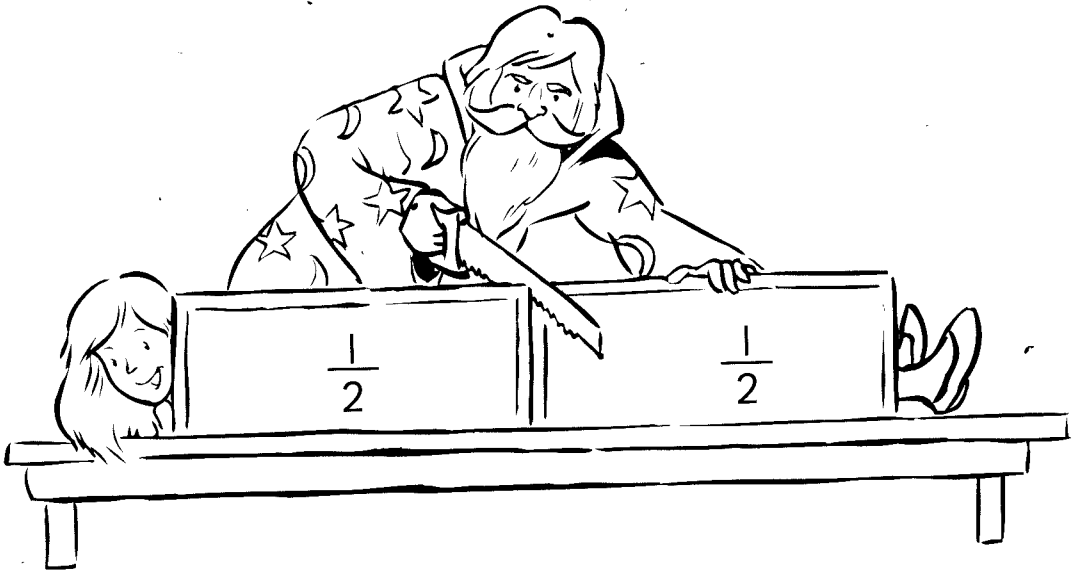

Colour $\frac{1}{4}$

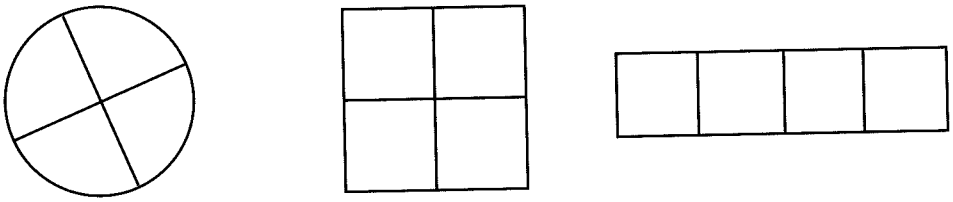

Colour $\frac{3}{4}$

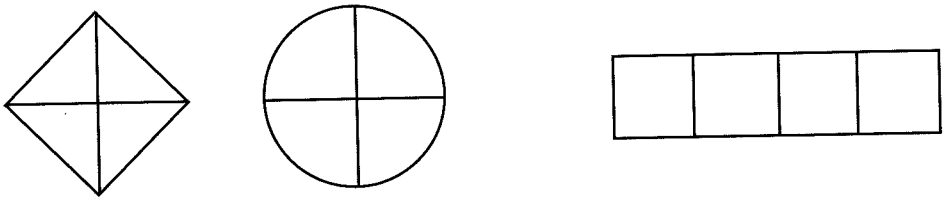

Colour $\frac{1}{2}$

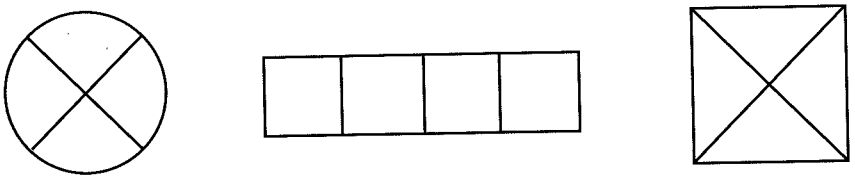

How many quarters are the same as one half? _____

How many halves are the same as one whole? _____

How many quarters are the same as one whole? _____

NO FUSS PHOTOCOPIABLE
SCHOLASTIC www.scholastic.co.uk